Rename Lower Test **Name_____**

Write a number sentence that describes each picture of equivalent fractions:
:

1.

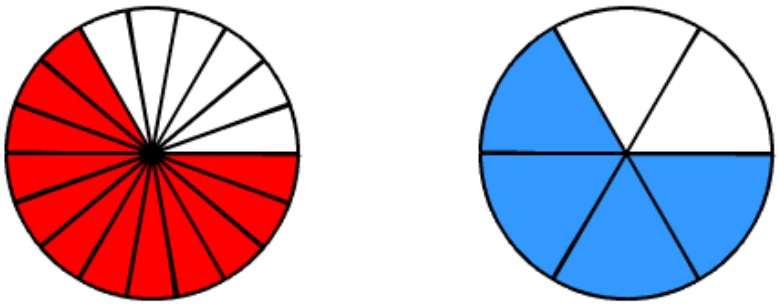

2.

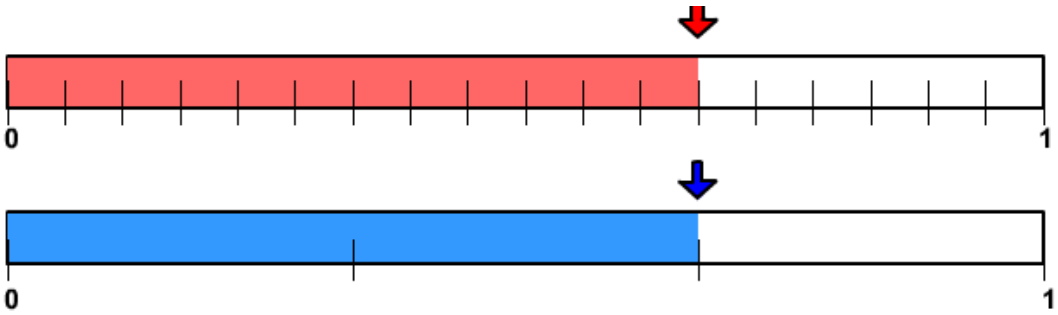

3.

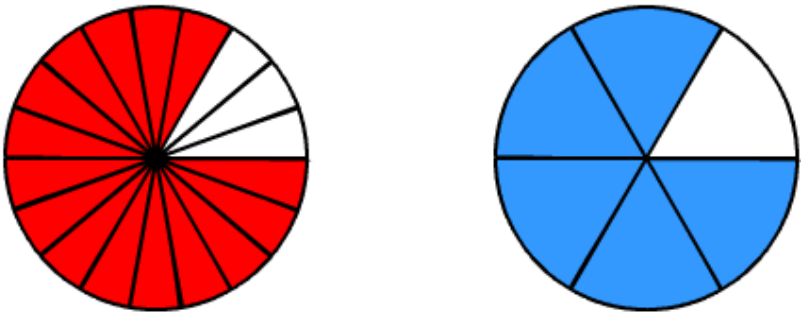

4.

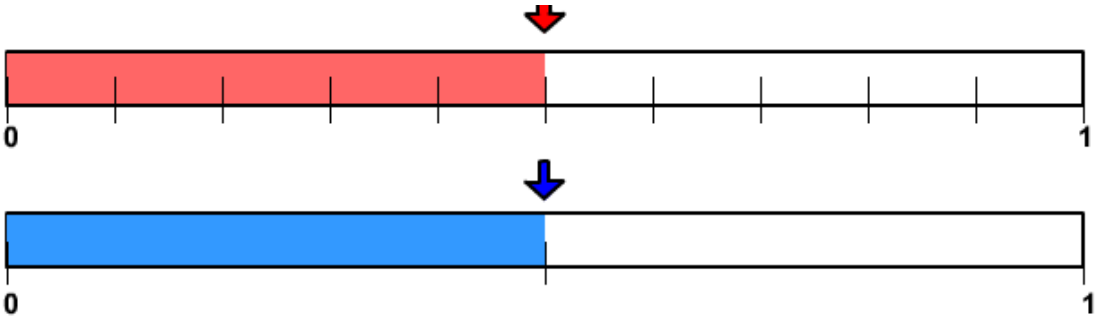

Shade the following equivalent fractions and complete the number sentence:

5

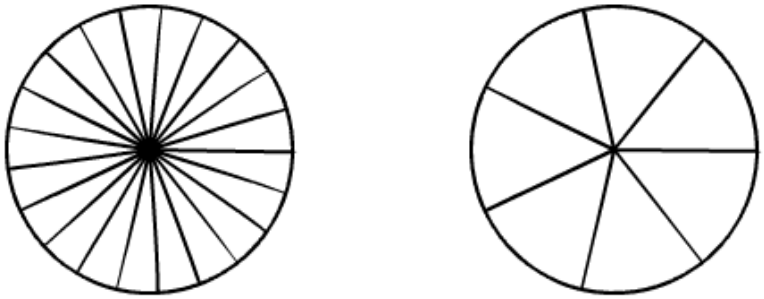

$\frac{12}{21}$ =

6.

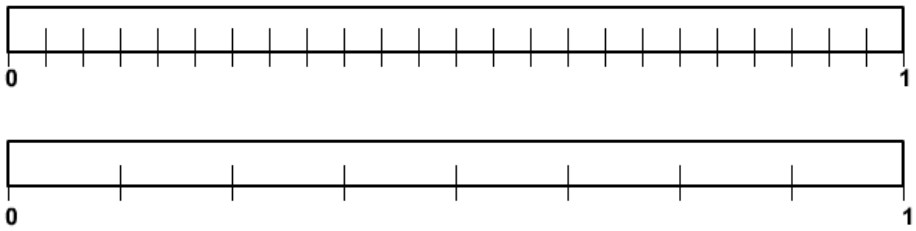

$\frac{15}{24}$ =

7.

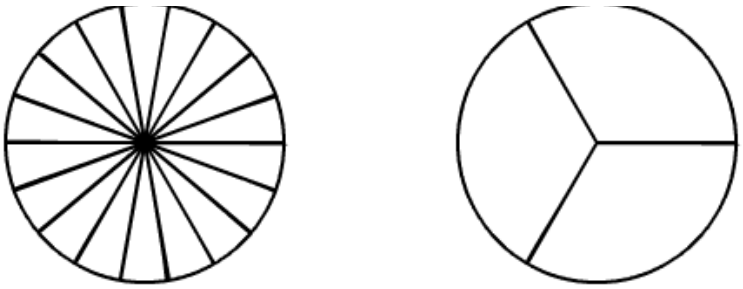

$\frac{6}{18}$ =

8.

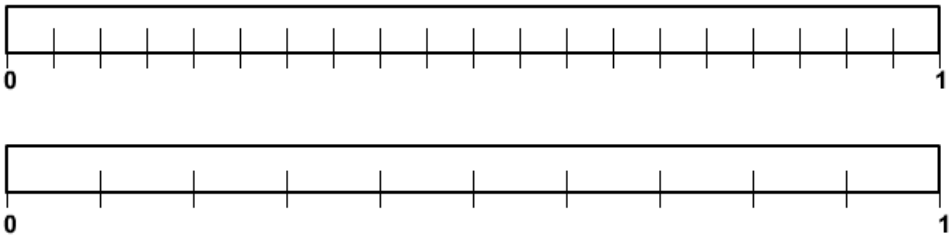

$\frac{12}{20}$ =

Complete the sentence by renaming in lowest terms:

9. $\frac{18}{32}$

10. $\frac{16}{32}$