# Divide Fractions Test

Name_____

Write a number sentence that describes each picture. The number sentence should show the dividend, the divisor and the quotient.

**1.**

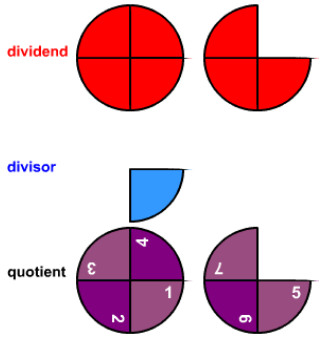


**2.**

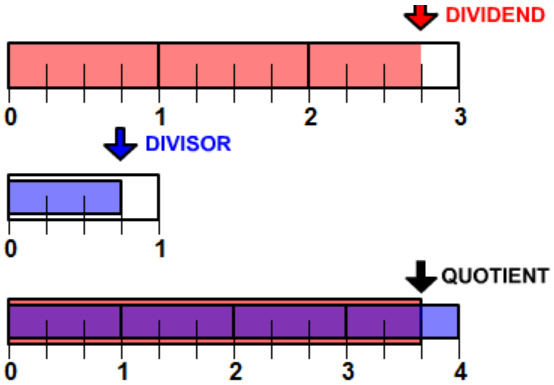


**3.**

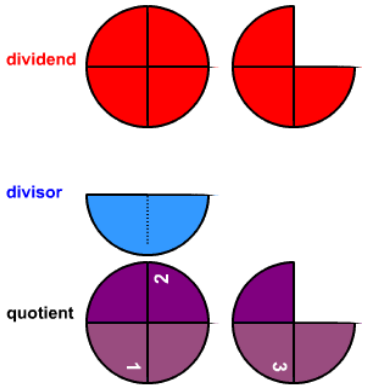


**4.**

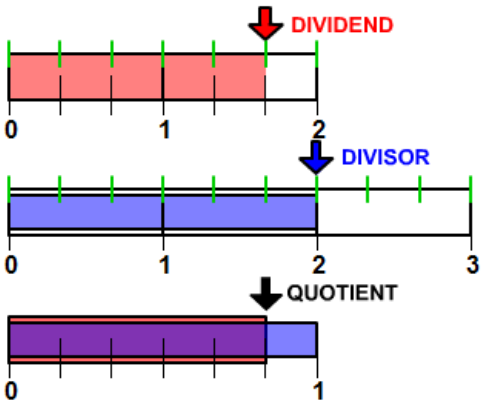

Shade the dividend, divisor, and quotient. Then complete the number sentence.

**5.**

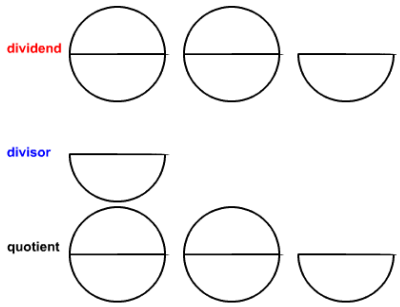


$2\frac{1}{2} \div \frac{1}{2} =$

**6.**

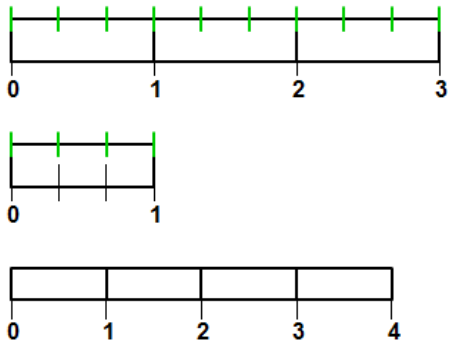


$2 \div \frac{2}{3} =$

**7.**

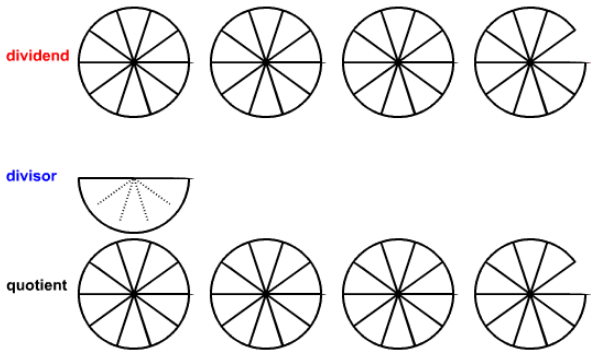


$3\frac{9}{10} \div \frac{1}{2} =$

**8.**

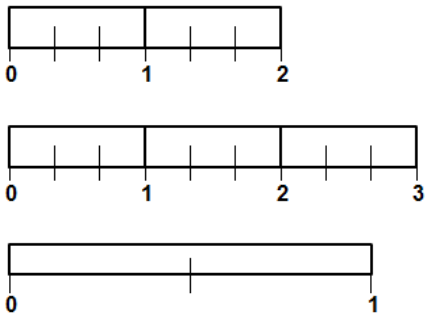


$1\frac{1}{3} \div 2\frac{2}{3} =$

Complete the number sentence using the given dividend and divisor.

**9.** $4\frac{2}{3} \div 5 =$

**10.** $6\frac{3}{5} \div 6 =$